Name: _____

Date: _____

Chart for Option 2:
Area of Land Coverage

	Map A 100 years ago		Map B 50 years ago		Map C Present	
Land coverage	km^2	%	km^2	%	km^2	%
Forest						
Grasslands						
Wetlands						
Residential						
Agricultural						
Stream						

Chart for Option 3:
Volume of Rain and Volume of Runoff

	Map A 100 years ago		Map B 50 years ago		Map C Present	
Land coverage and % runoff	volume m^3	runoff m^3	volume m^3	runoff m^3	volume m^3	runoff m^3
Forest 20% runoff						
Grasslands 10% runoff						
Wetlands 5% runoff						
Residential 90% runoff						
Agricultural 30% runoff						
Total runofff						
Total runoff plus stream discharge (5,550,000 m^3)						

Color Me a Watershed © 1995, 2011 Project WET Foundation and Council for Environmental Education
Project WET Curriculum and Activity Guide, Generation 2.0 © 2011 Project WET Foundation

Map A:

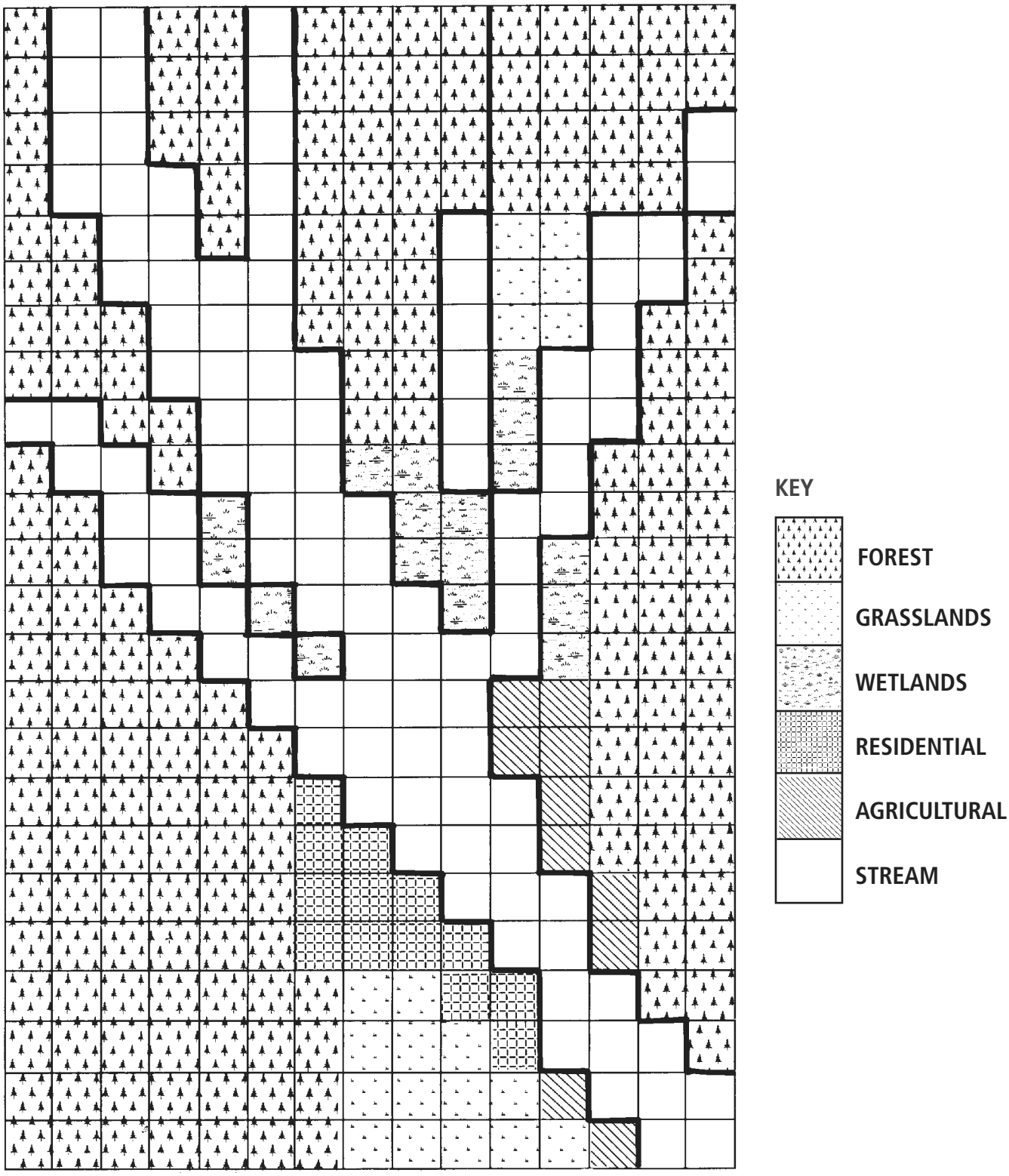

100 Years Ago

Color Me a Watershed © 1995, 2011 Project WET Foundation and Council for Environmental Education
Project WET Curriculum and Activity Guide, Generation 2.0 © 2011 Project WET Foundation

Map B:

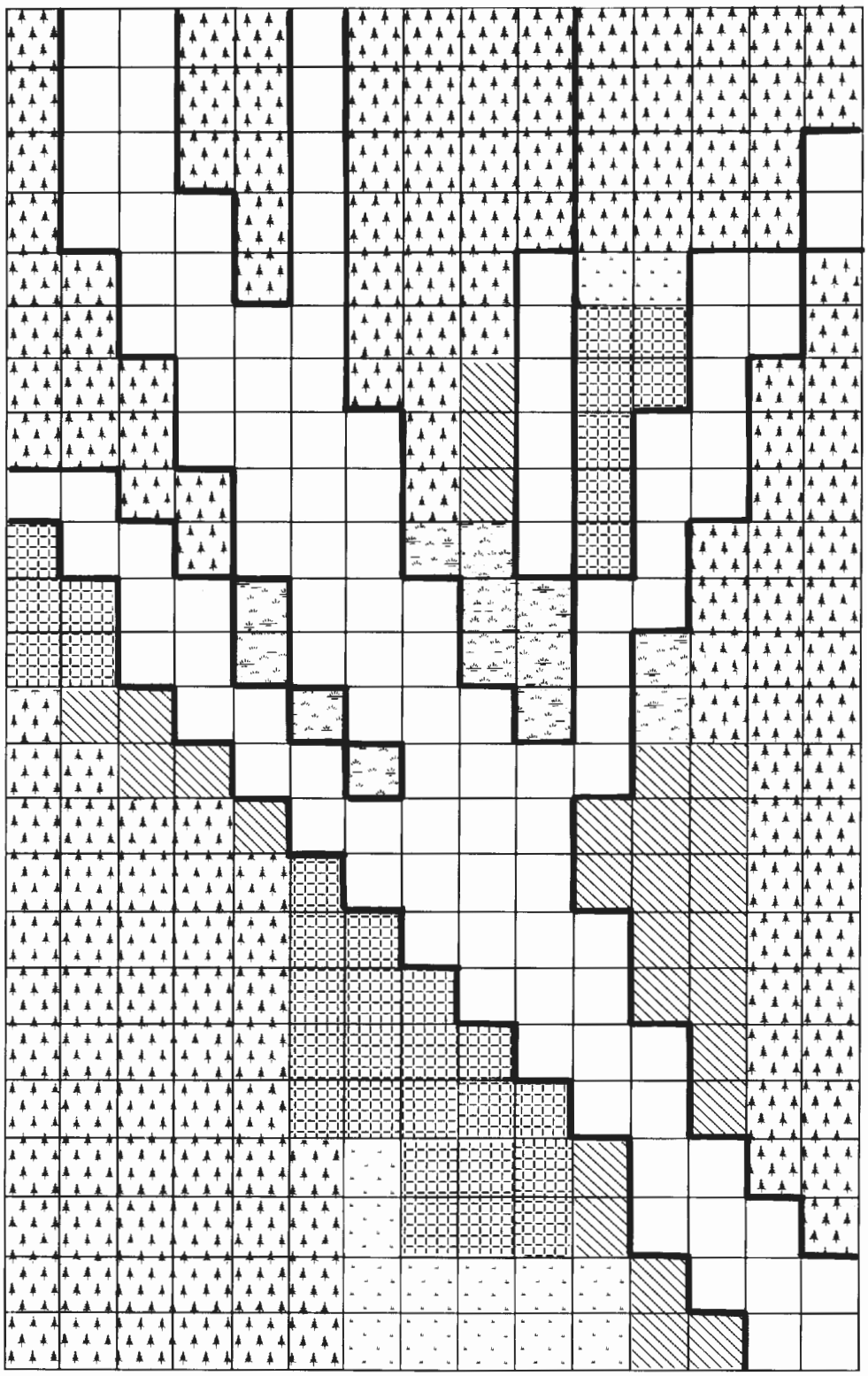

50 Years Ago

KEY

- FOREST
- GRASSLANDS
- WETLANDS
- RESIDENTIAL
- AGRICULTURAL
- STREAM

Color Me a Watershed © 1995, 2011 Project WET Foundation and Council for Environmental Education
Project WET Curriculum and Activity Guide, Generation 2.0 © 2011 Project WET Foundation

Map C:
Present

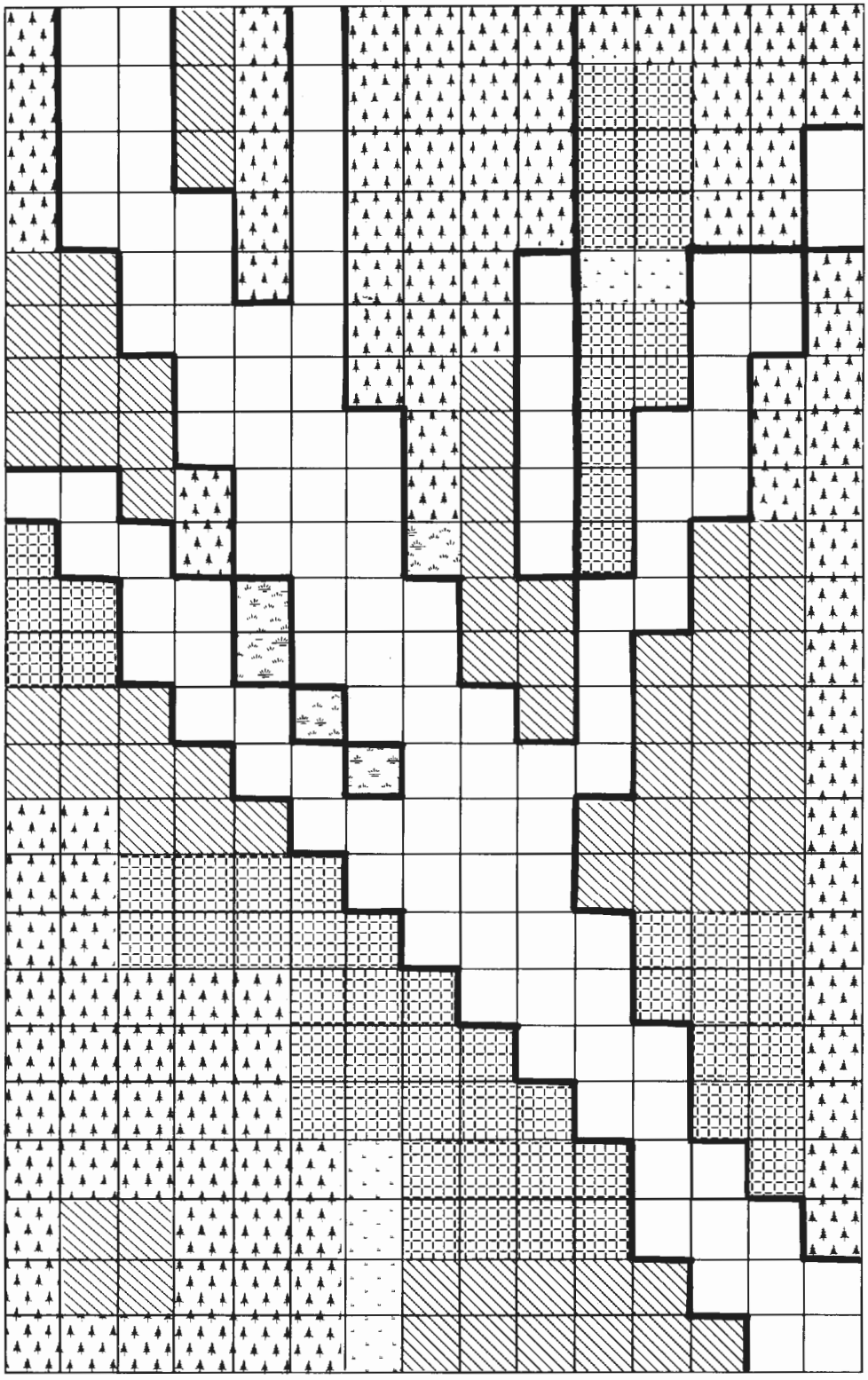

KEY

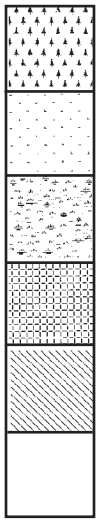

FOREST

GRASSLANDS

WETLANDS

RESIDENTIAL

AGRICULTURAL

STREAM

Color Me a Watershed © 1995, 2011 Project WET Foundation and Council for Environmental Education
Project WET Curriculum and Activity Guide, Generation 2.0 © 2011 Project WET Foundation